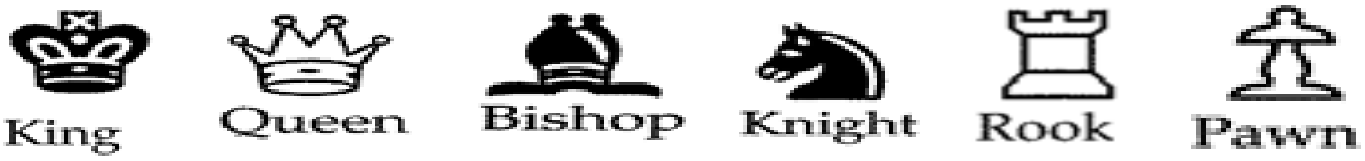

Name _____ Grade _____ Score _____

Use chess notation to answer the questions below.

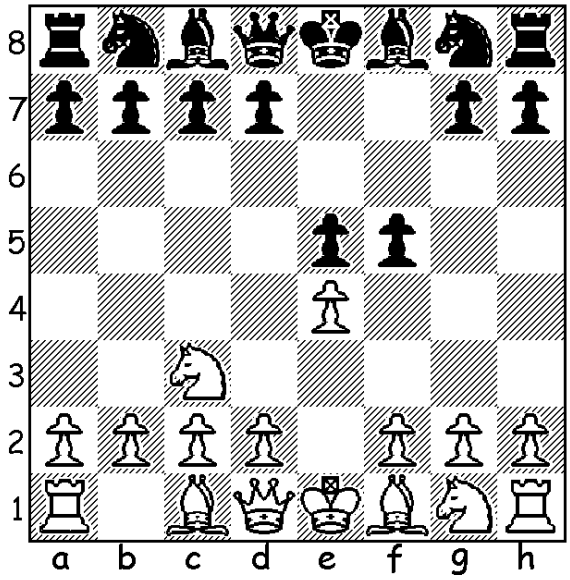

1. White to move. Write the move that puts the black king in check.

_____

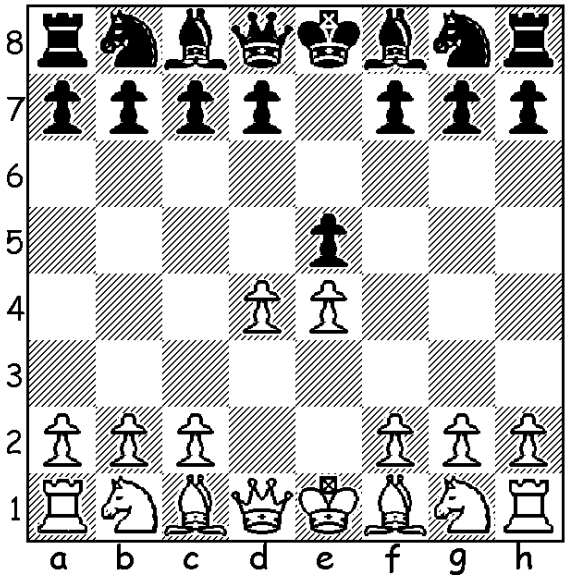

2. Black to move. Write the move that puts the white king in check.

_____

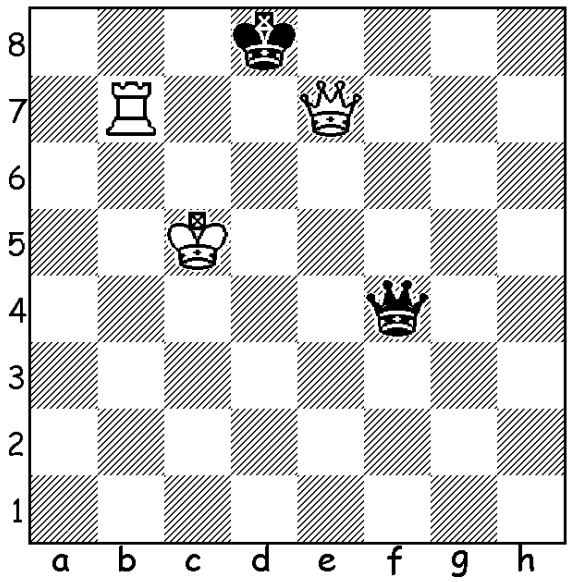

3. Black to move. Write the move that removes the black king from check.

_____

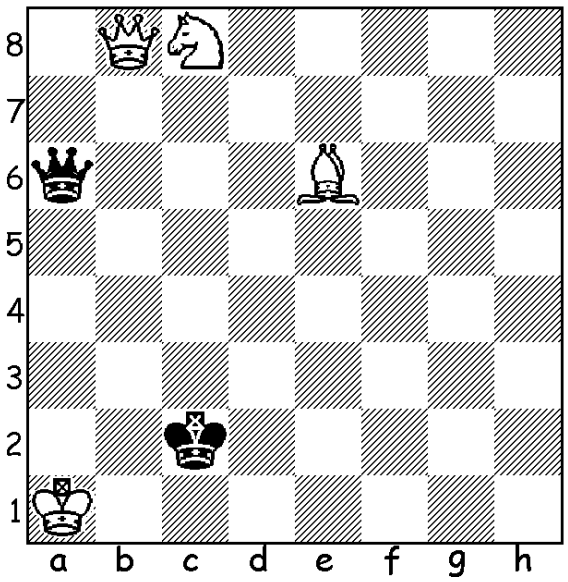

4. White to move. Write the move that removes the white king from check.

_____

Created by Progress With Chess

A passing score advances to INTERMEDIATE LEVEL

Knight Level A

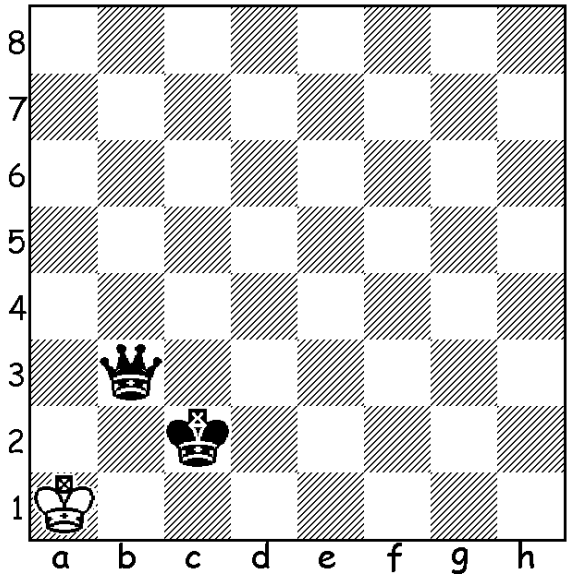

5. White to move. Circle answer below.

The white king is in: Check

Checkmate Stalemate None

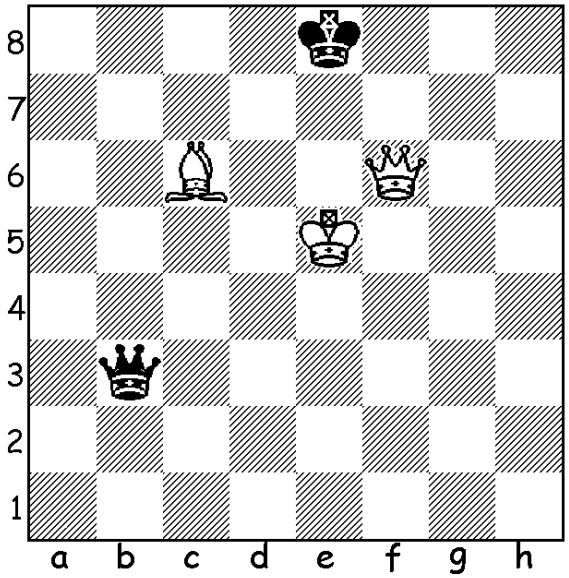

6. Black to move. Circle answer below.

The black king is in: Check

Checkmate Stalemate None

Use chess notation to answer the questions below.

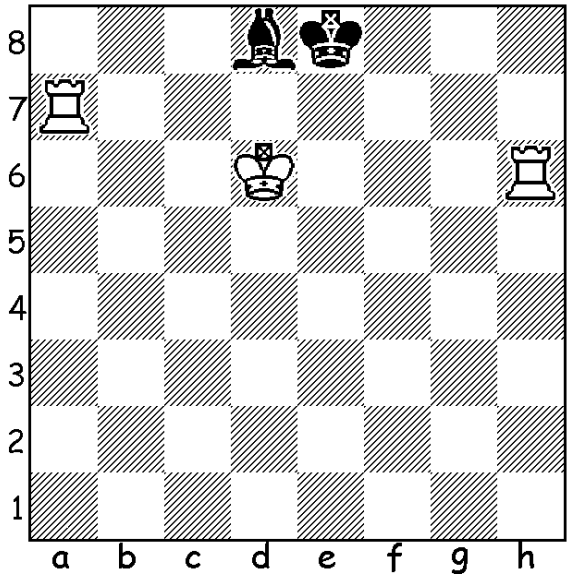

7. White to move. Write the move that puts the black king in checkmate.

_____

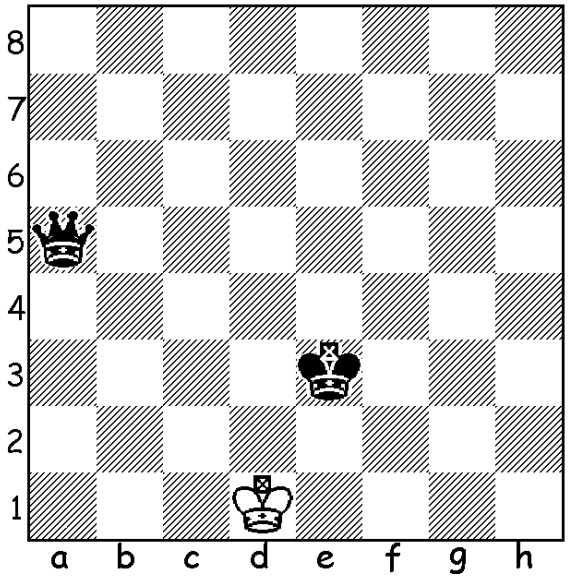

8. Black to move. Write the move that puts the white king in checkmate.

_____

Instructor _____**School** _____ **Date** _____