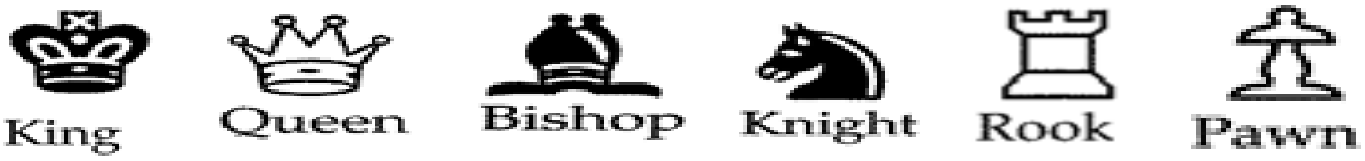

Name _____ Grade _____ Score _____

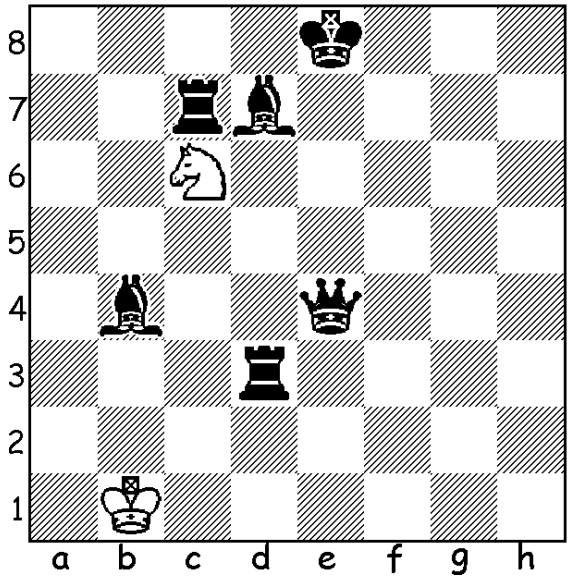

1.

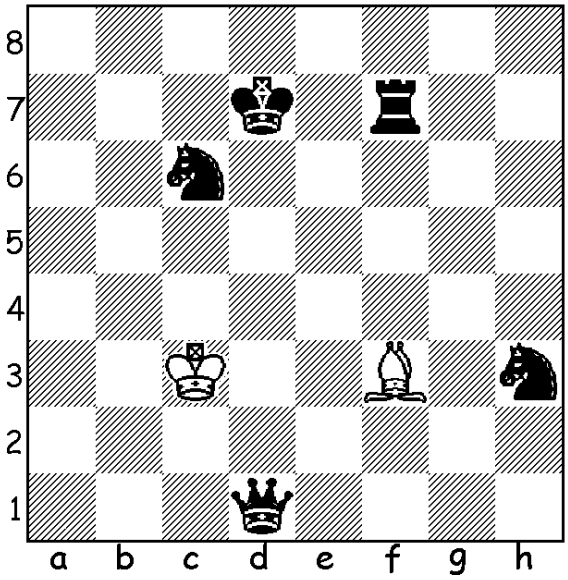

Circle every piece that the white knight is able to capture.

2.

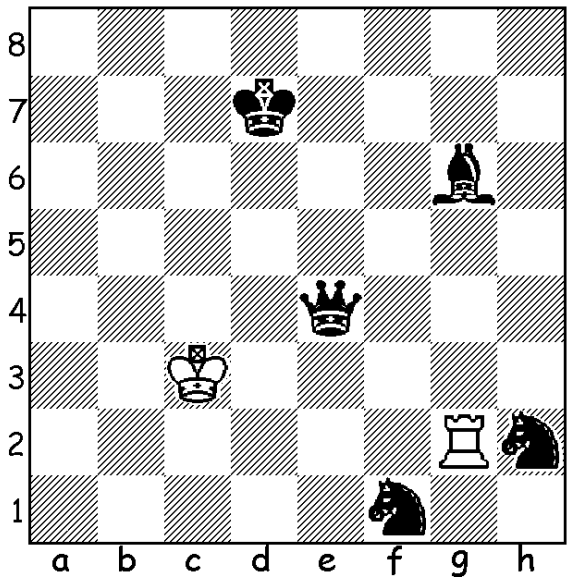

Circle every piece that the white bishop is able to capture.

3.

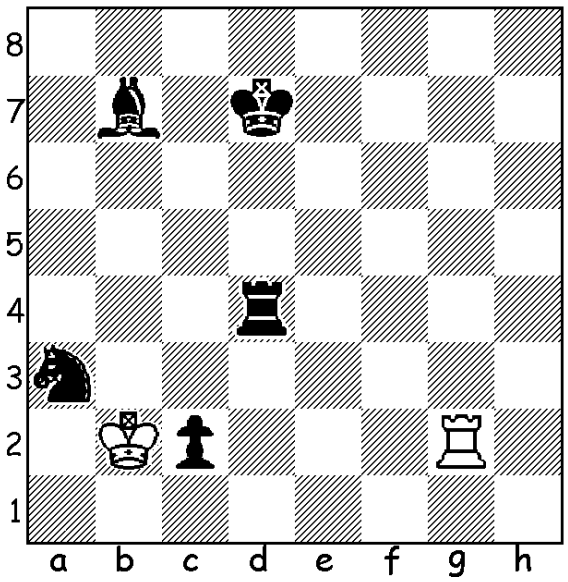

Circle every piece that the white rook is able to capture.

4. Circle every piece that the white king is able to capture.

Created by Progress With Chess
A passing score advances to NOVICE LEVEL

Pawn Level A

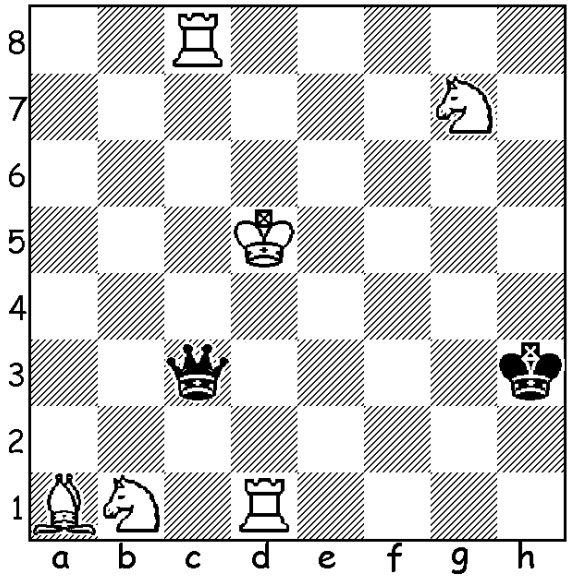

5.

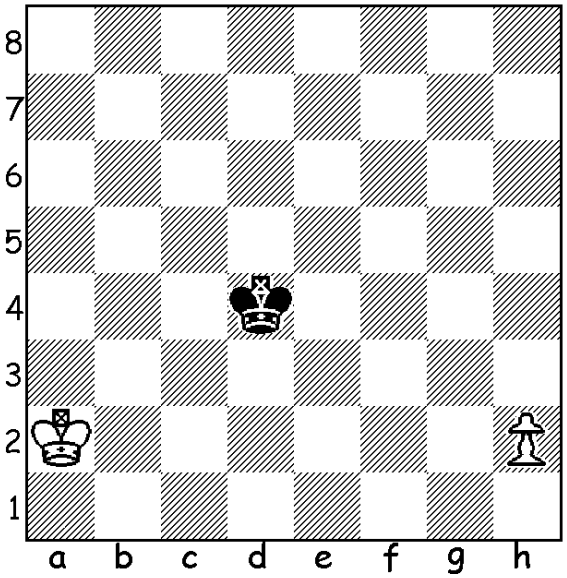

Circle every piece the black queen is able to capture.

6.

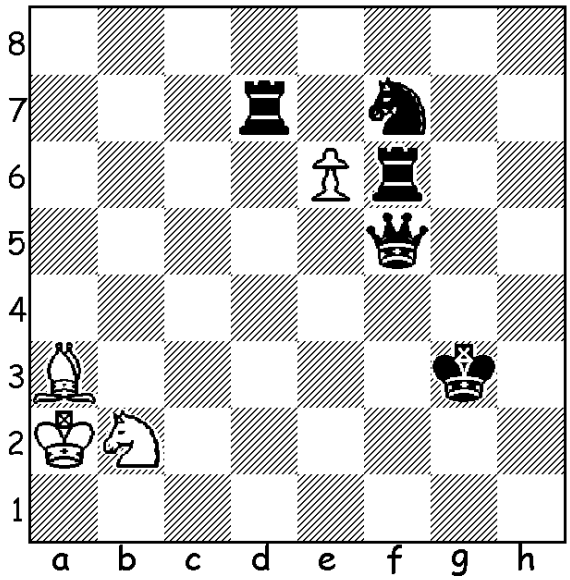

Mark each square that the white pawn is able to move to with an X.

7.

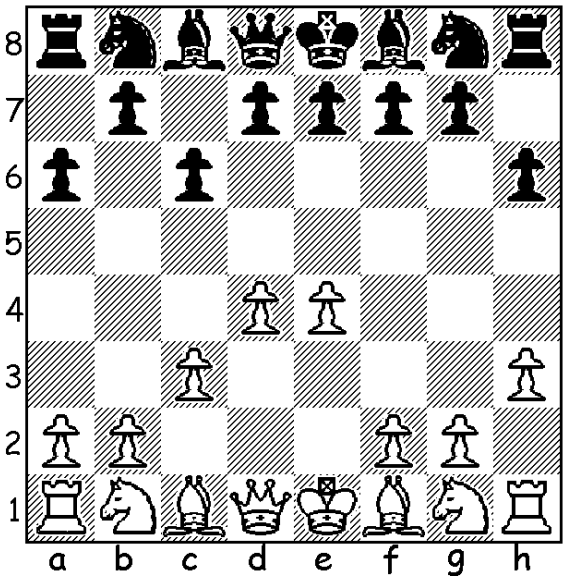

Circle every piece that the white pawn is able to capture.

8. Draw an X on the only square the **black** knight (either one) is able to move to.

Instructor _____**School** _____ **Date** _____