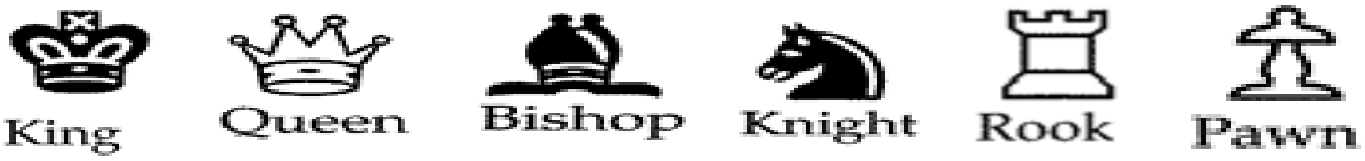

Name _____ Grade _____ Score _____

Use chess notation to answer the questions below.

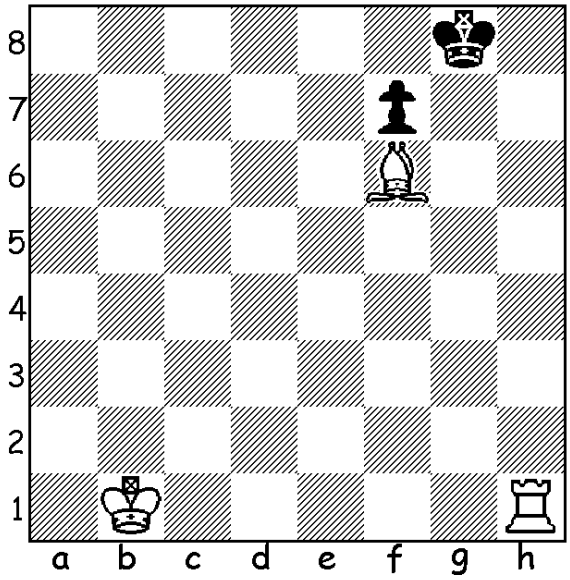

1. White to move. Write the move that checkmates the black king.

_____

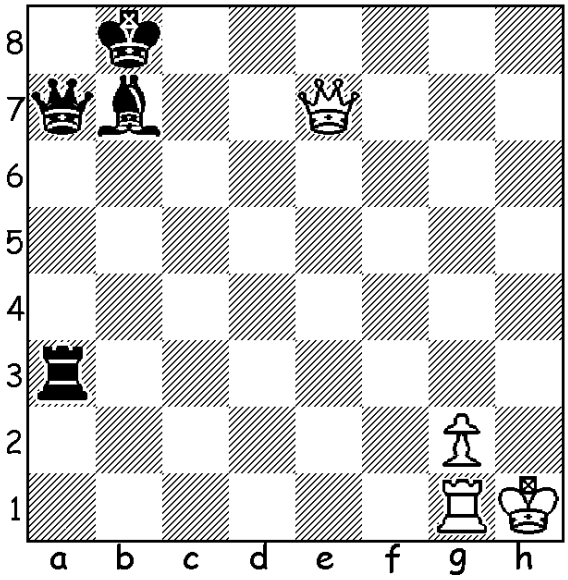

2. Black to move. Write the move that checkmates the white king.

_____

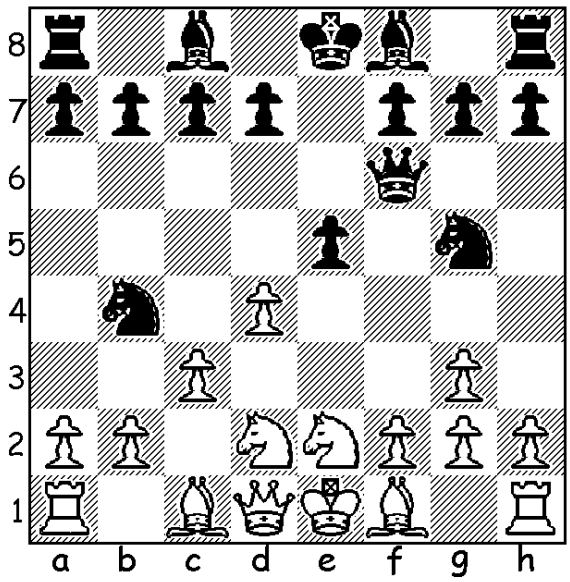

3. Black to move. Write the move that checkmates the white king.

_____

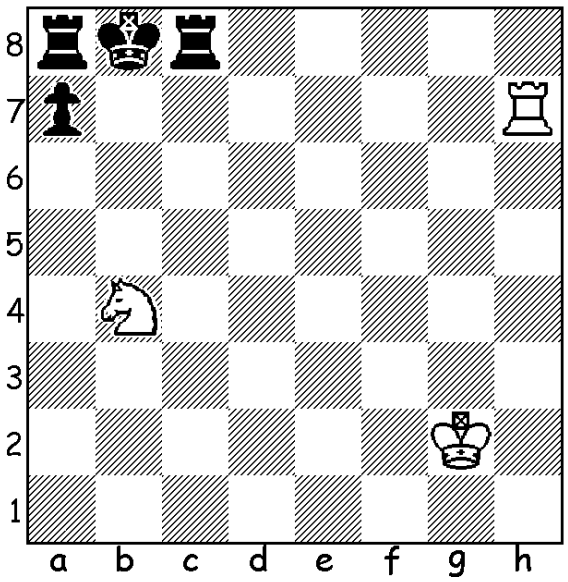

4. White to move. Write the move that checkmates the black king.

_____

Created by Progress With Chess

A passing score advances to ADVANCED LEVEL

Rook Level P

Use chess notation to answer the questions below.

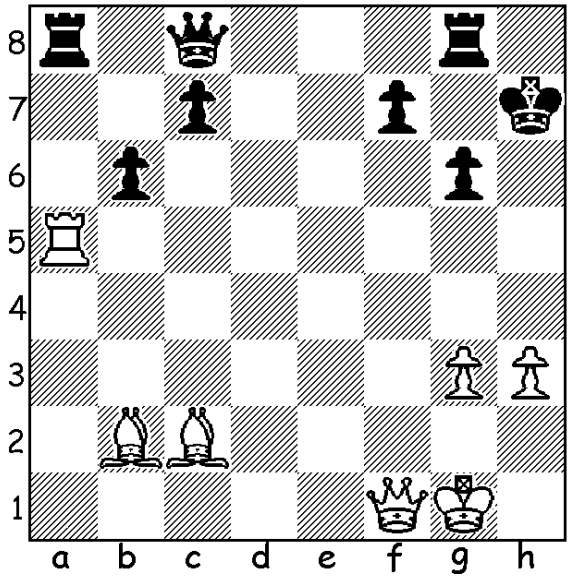

5. White to move. Write the move that checkmates the black king.

_____

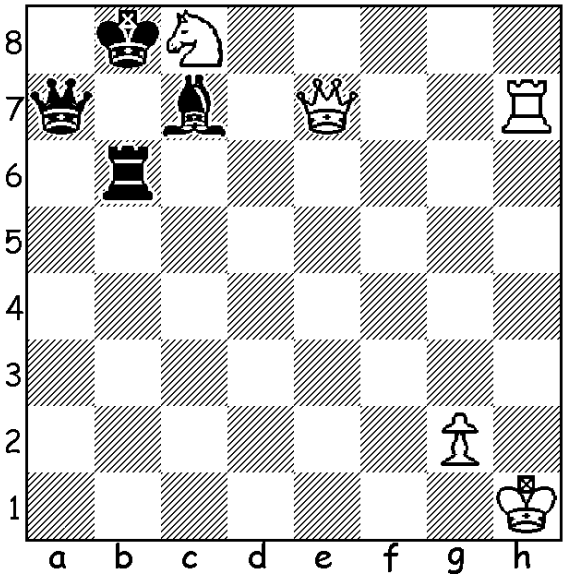

6. Black to move. Write the move that checkmates the white king.

_____

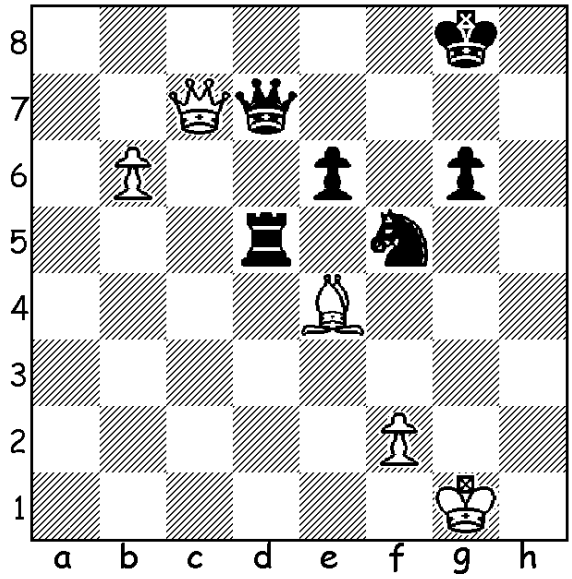

7. White to move. Write the move that wins a valuable piece in exchange for one of lesser value.

_____

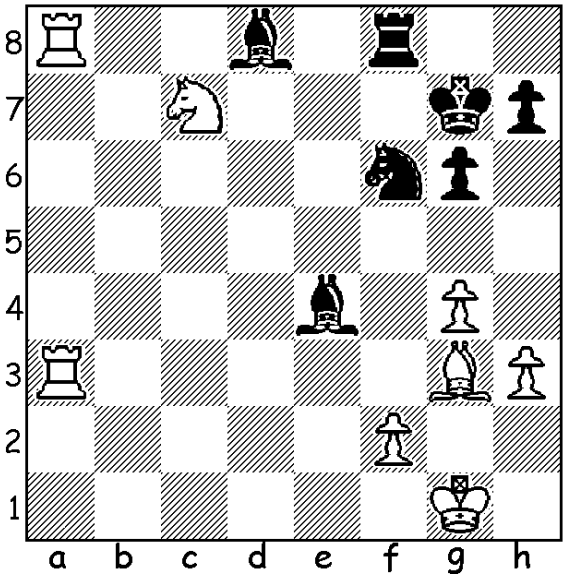

8. Black to move. Write the move that wins a valuable piece in exchange for one of lesser value.

_____

Instructor _____**School** _____ **Date** _____